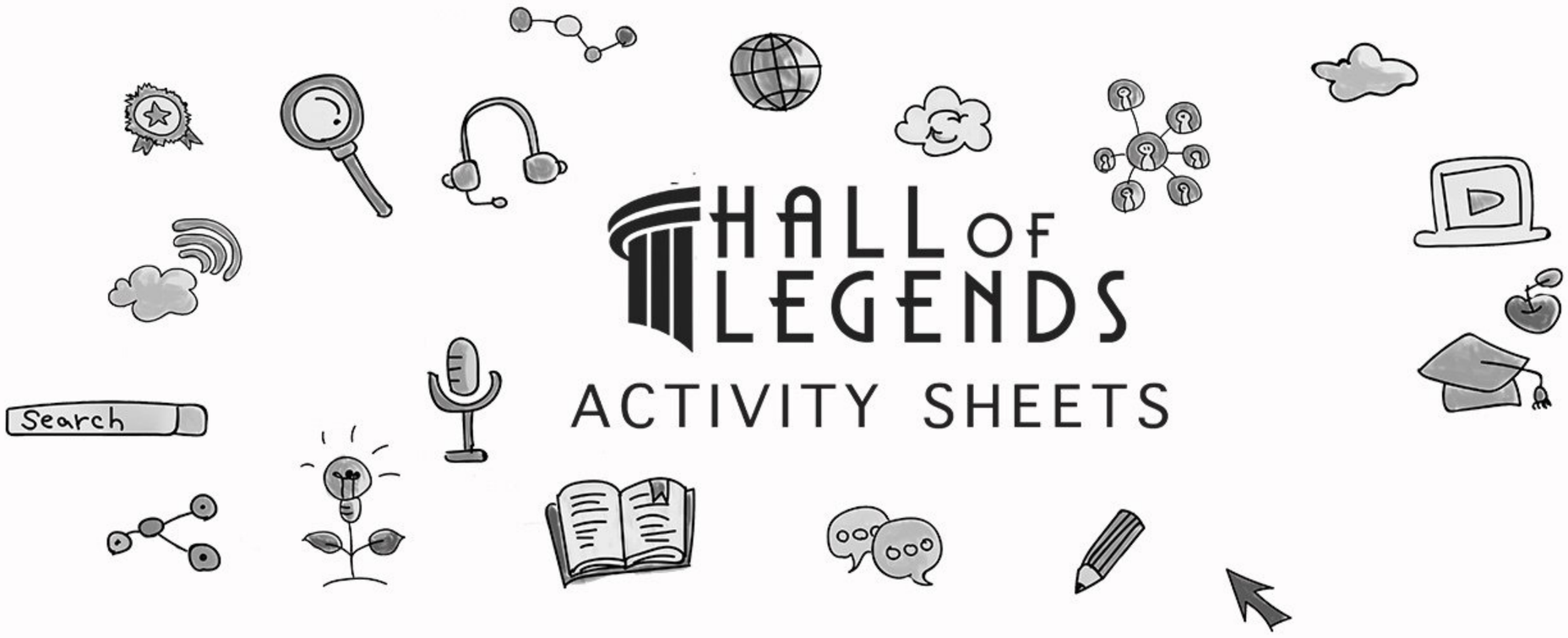

How many toy-cars are still needed to make **10**? (Circle the correct number).

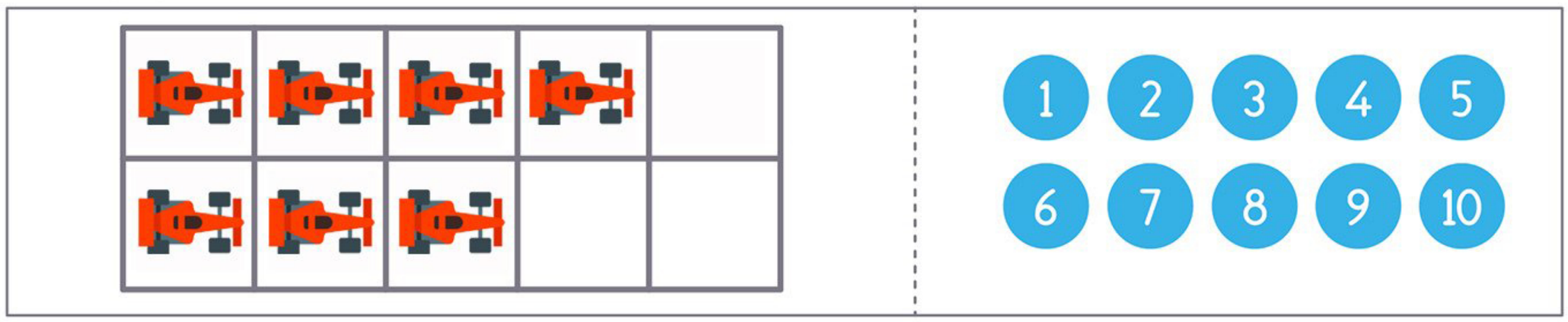

How many peanuts are still needed to make **10**? (Circle the correct number).

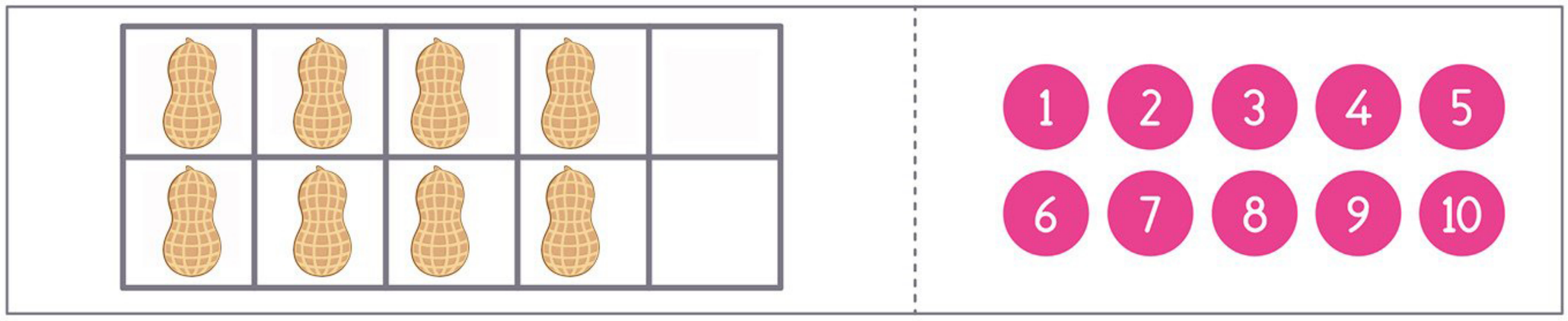

How many toy-planes are still needed to make **10**? (Circle the correct number).

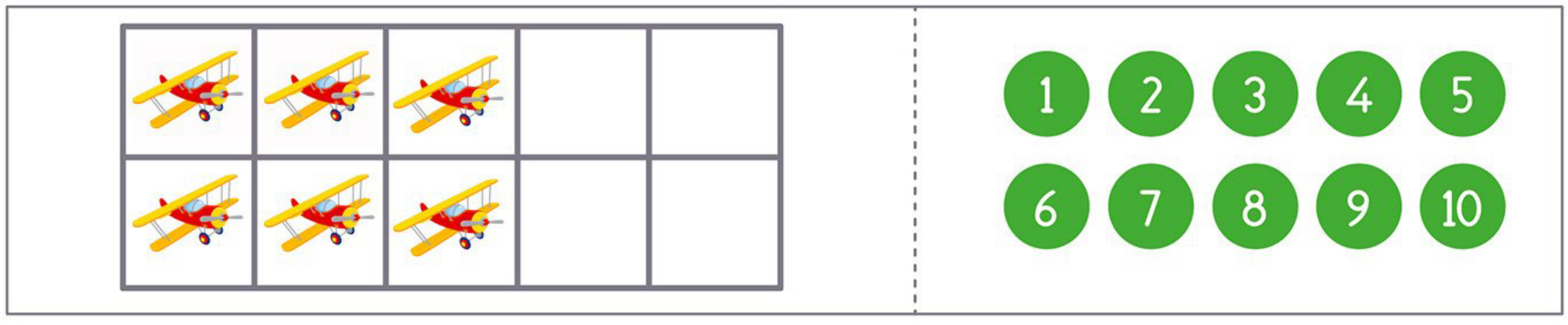

How many beach balls are still needed to make **10**? (Circle the correct number).

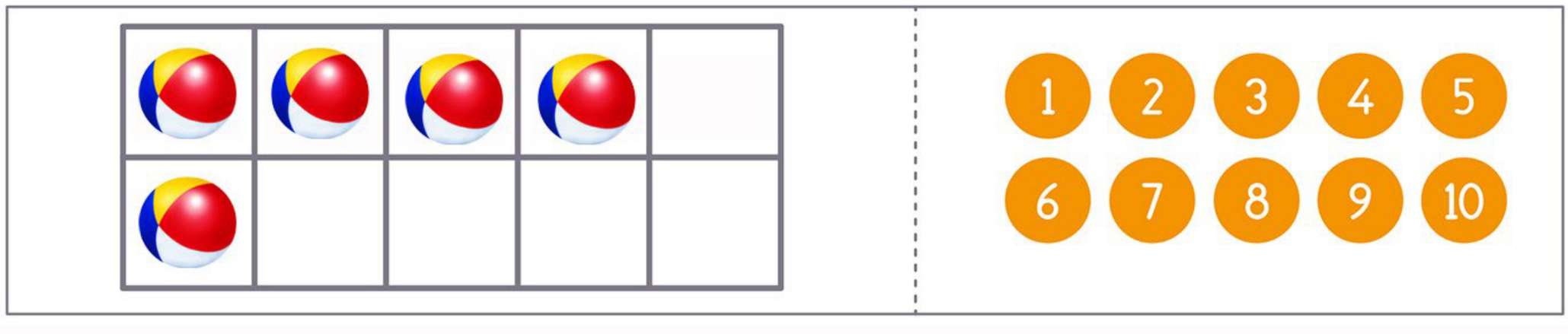